I decimi

1 Colora la frazione indicata e scrivi il numero decimale corrispondente, come nell'esempio.

a)

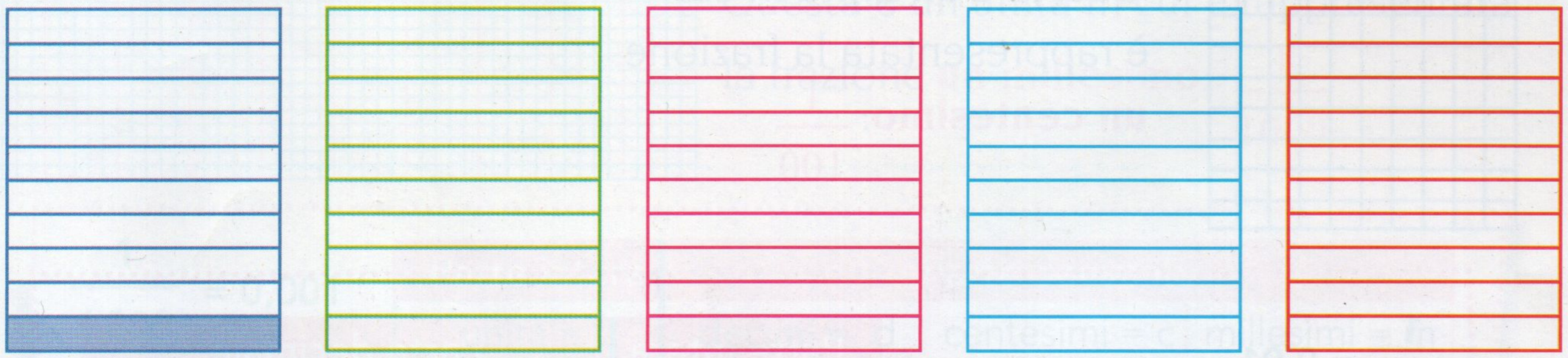

$\frac{1}{10}$	$\frac{2}{10}$	$\frac{3}{10}$	$\frac{4}{10}$	$\frac{5}{10}$
0,1	.....	.....	.....	.....

b)

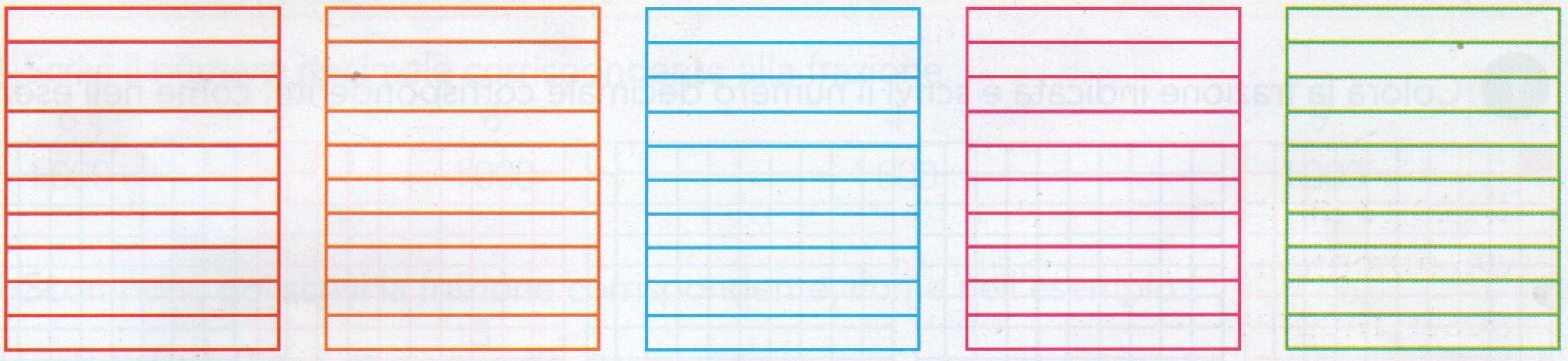

$\frac{6}{10}$	$\frac{7}{10}$	$\frac{8}{10}$	$\frac{9}{10}$	$\frac{10}{10}$
.....	.....	.....	.....	.....

2

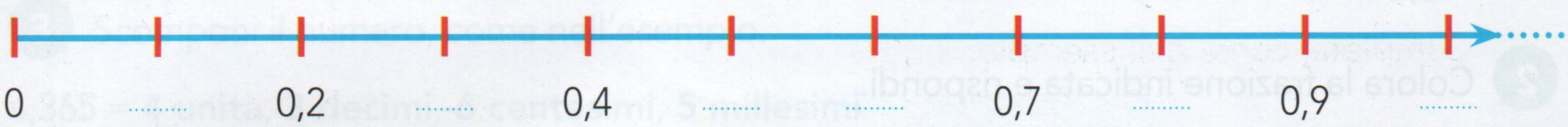

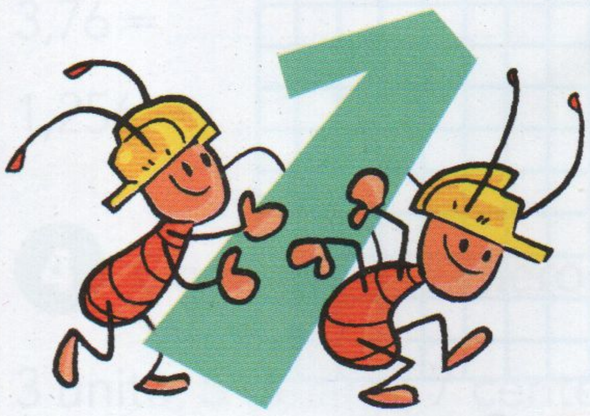

Completa la linea dei numeri da 0 a 1.

3 Completa per formare il numero 1.

0,1 + ... = 1	0,4 + ... = 1	0,7 + ... = 1
0,2 + ... = 1	0,5 + ... = 1	0,8 + ... = 1
0,3 + ... = 1	0,6 + ... = 1	0,9 + ... = 1

4

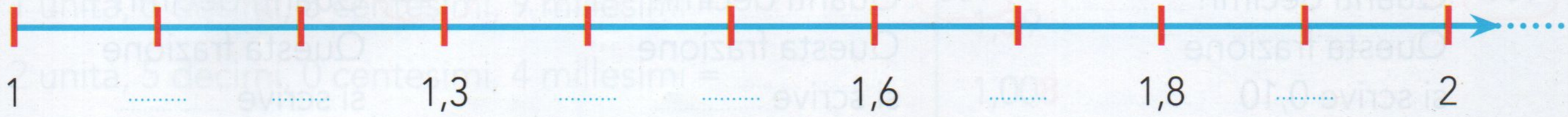

Completa la linea dei numeri da 1 a 2.